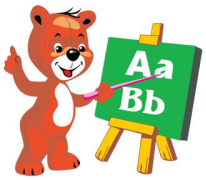

Name _____
Date _____

Measure the Area of a Square

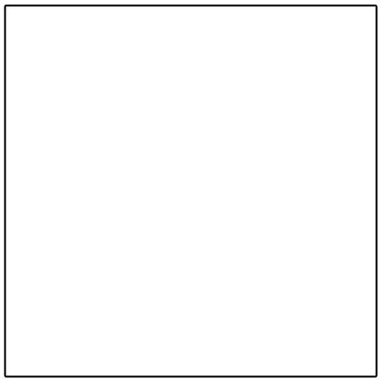

5cm

Area = _____

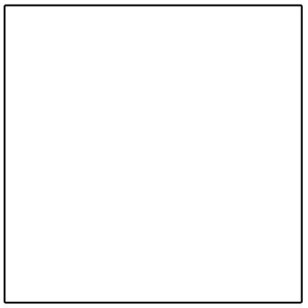

4cm

Area = _____

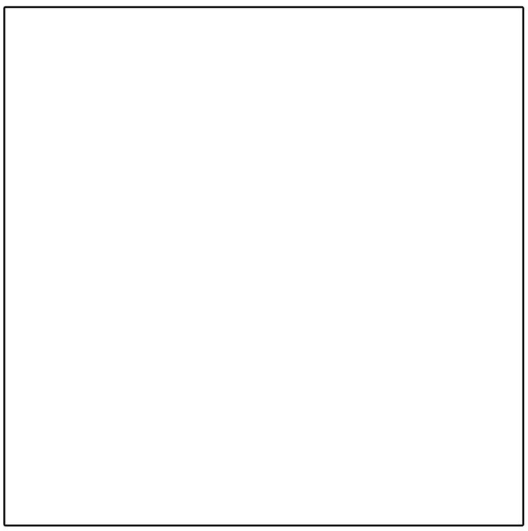

7cm

Area = _____

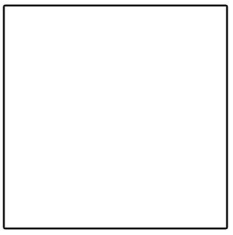

3cm

Area = _____

Grade

☆ ☆ ☆
☆ ☆

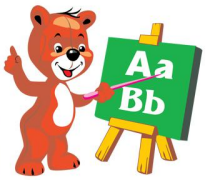

Name _____
Date _____

Measure the Area of a Square

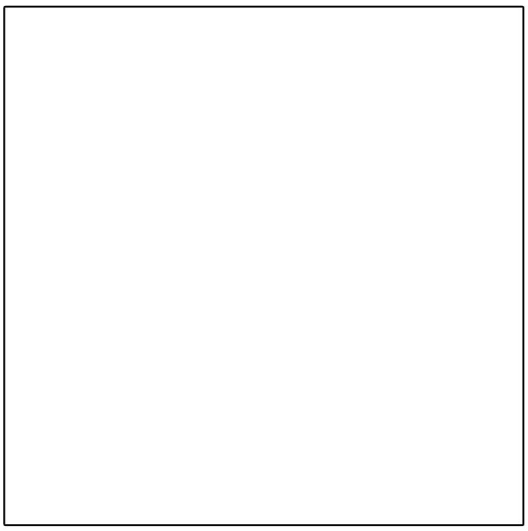

7.0 cm

Area = _____

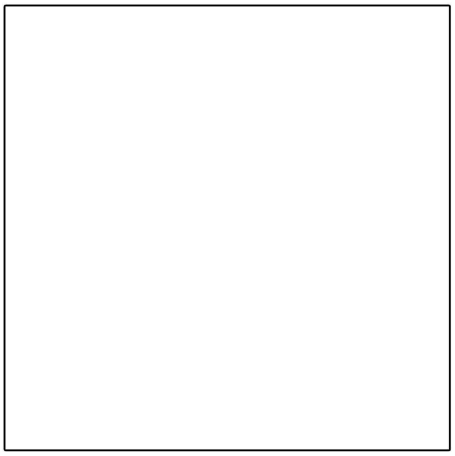

6.0 cm

Area = _____

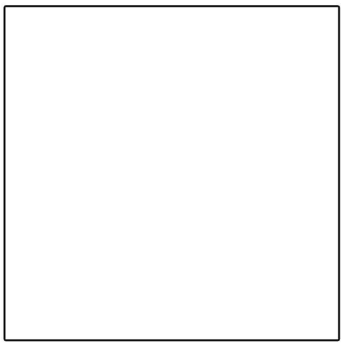

4.5 cm

Area = _____

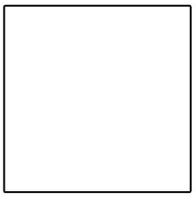

2.5 cm

Area = _____

Grade

☆ ☆ ☆
☆ ☆

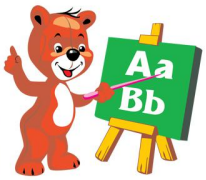

Name _____
Date _____

Measure the Area of a Square

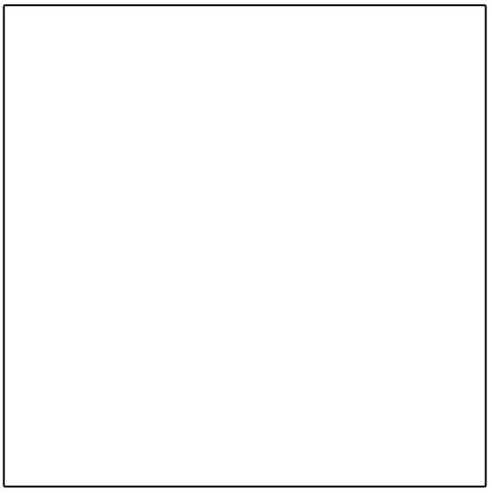

7.5 cm

Area = _____

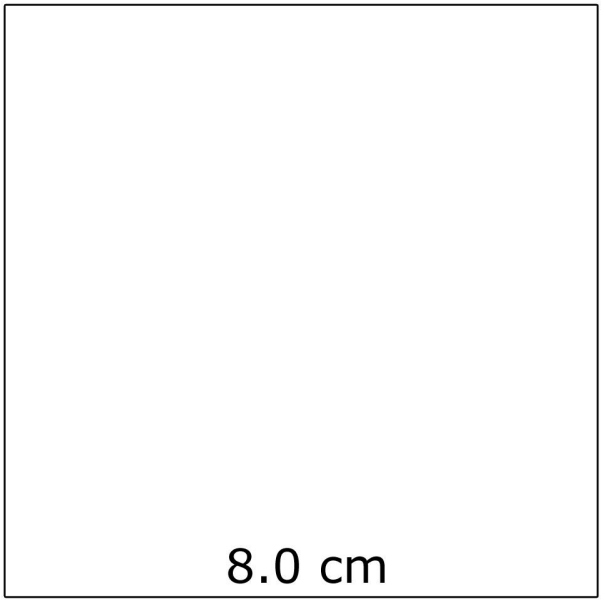

Area = _____

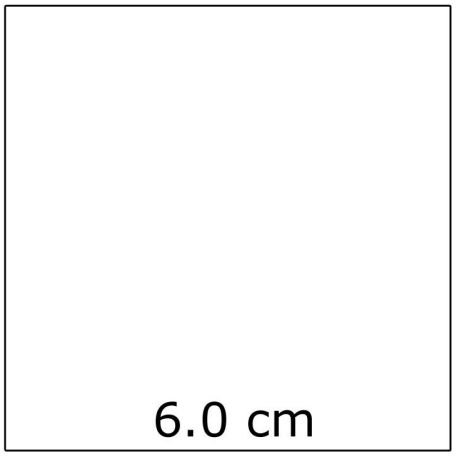

Area = _____

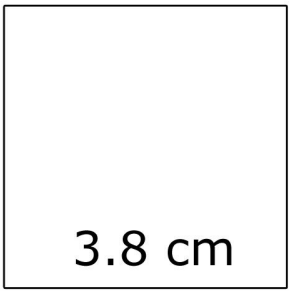

Area = _____

Grade

☆ ☆ ☆
☆ ☆

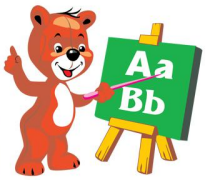

Name _____
Date _____

Measure the Area of a Square

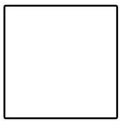

1.5 cm

Area = _____

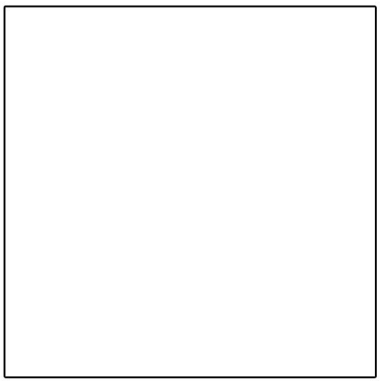

5.0 cm

Area = _____

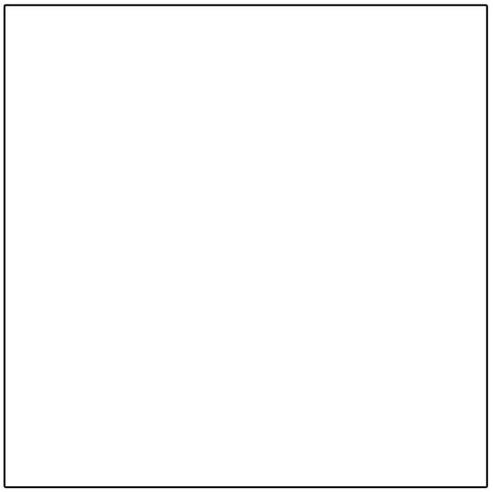

6.5 cm

Area = _____

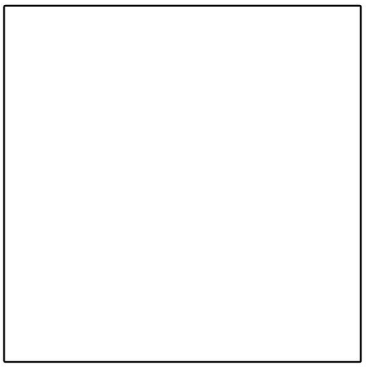

4.8 cm

Area = _____

Grade

☆ ☆ ☆
☆ ☆

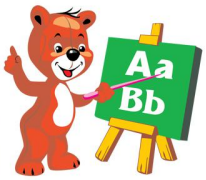

Name _____
Date _____

Measure the Area of a Square

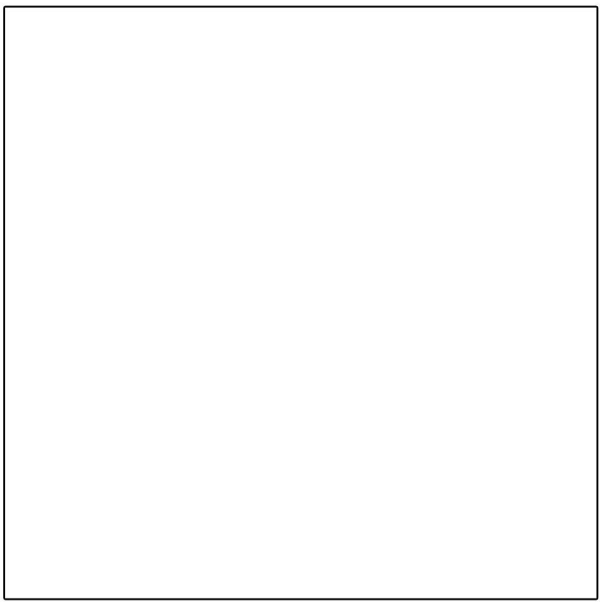

8.0 cm

Area = _____

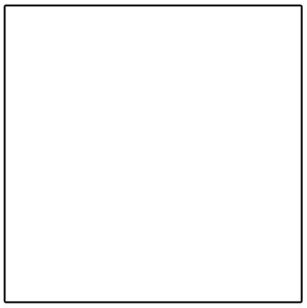

4.0 cm

Area = _____

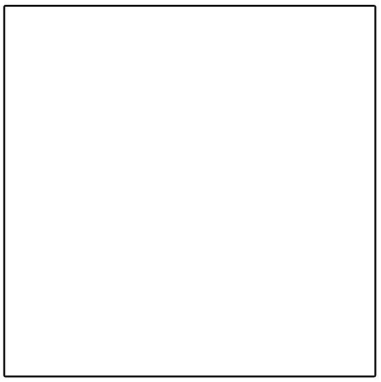

5.0 cm

Area = _____

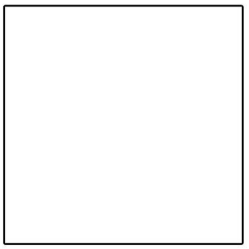

3.2 cm

Area = _____

Grade

☆ ☆ ☆
☆ ☆