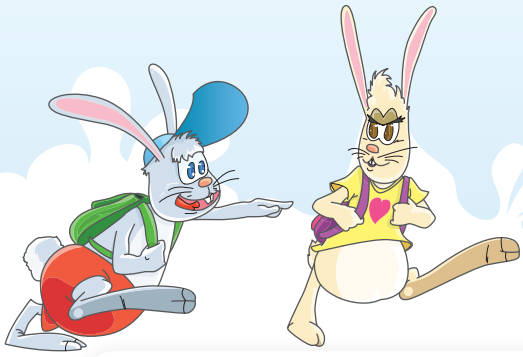

Name: _____ Class: _____

Addition

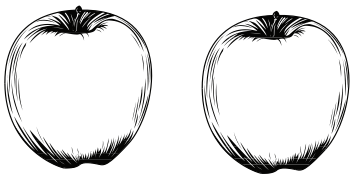

Learn how to add fruits and animals. The pictures will aid in solving each problem.

1.

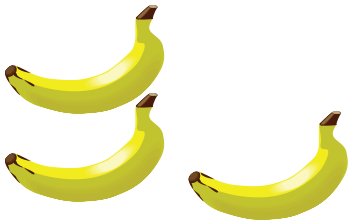

1 + 1 =

2.

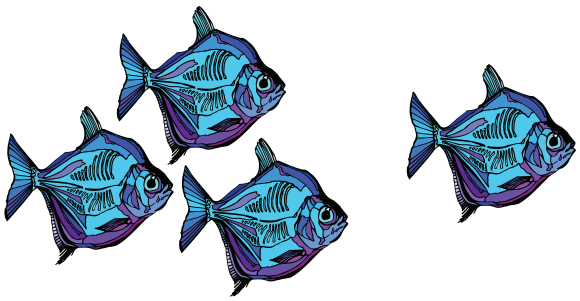

2 + 1 =

3.

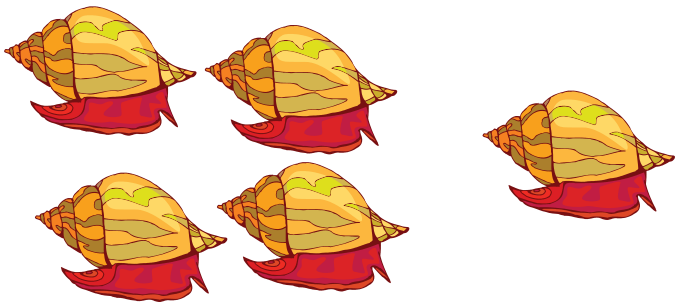

3 + 1 =

4.

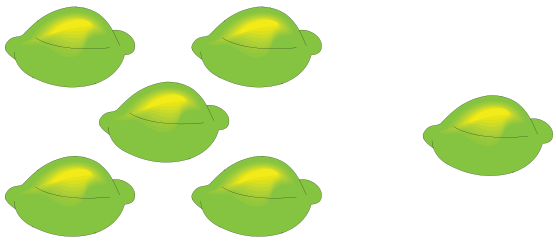

4 + 1 =

5.

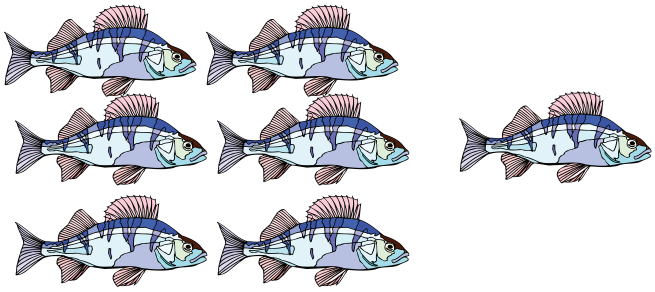

5 + 1 =

6. 6 + 1 =