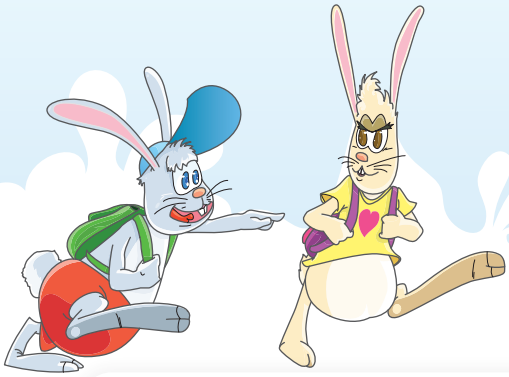

Name: _____ Class: _____

Addition

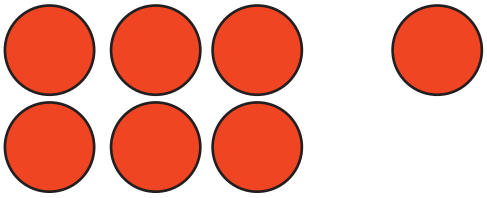

Find the sum of the two numbers. Let the circles guide you.

1.

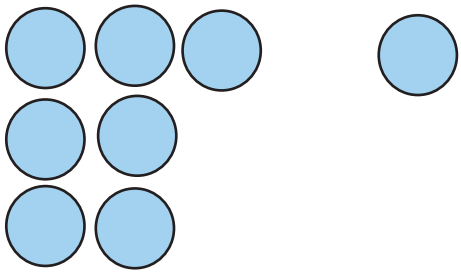

6 + 1 =

2.

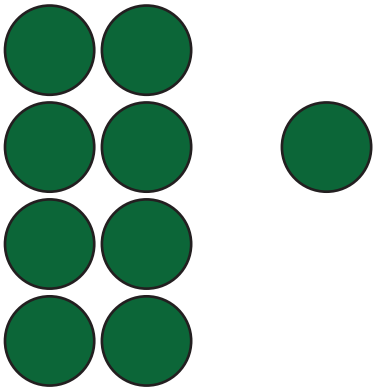

7 + 1 =

3.

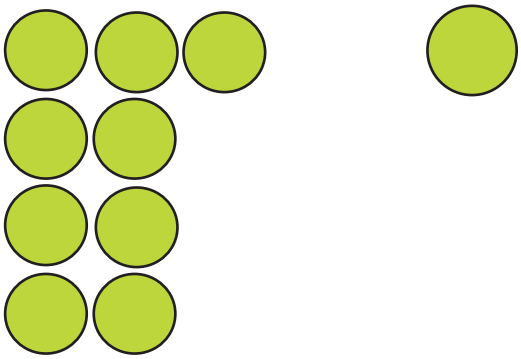

8 + 1 =

4.

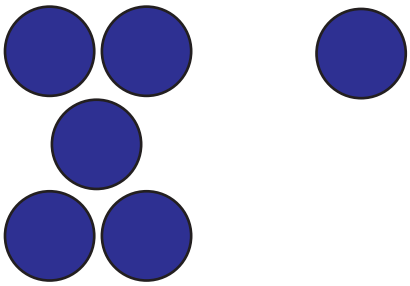

9 + 1 =

5.

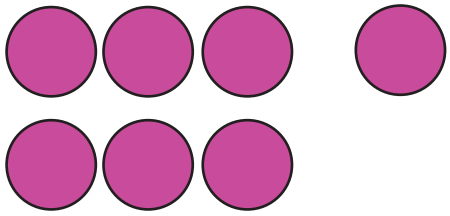

5 + 1 =

6. 6 + 1 =