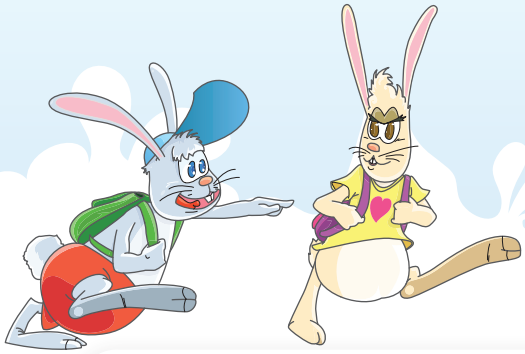

Name: _____ Class: _____

Multiplication

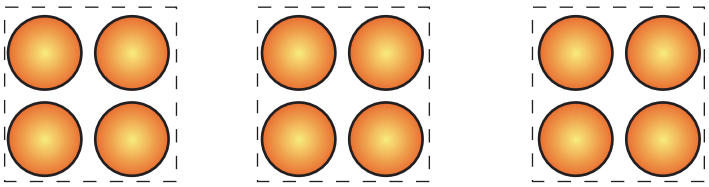

1.

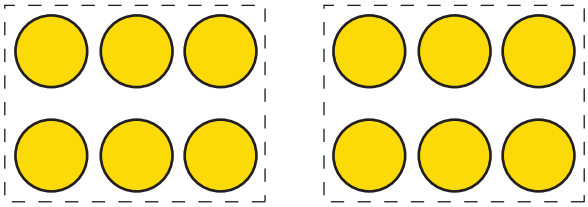

$4 \times 3 =$

2.

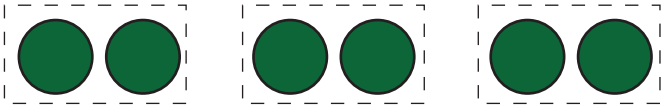

$6 \times 2 =$

3.

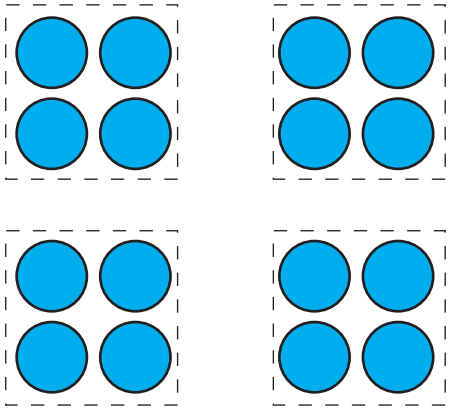

$2 \times 3 =$

4.

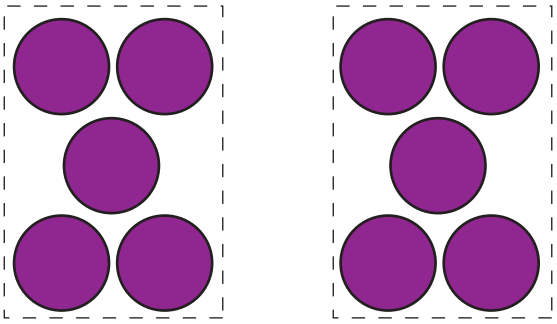

$4 \times 4 =$

5.

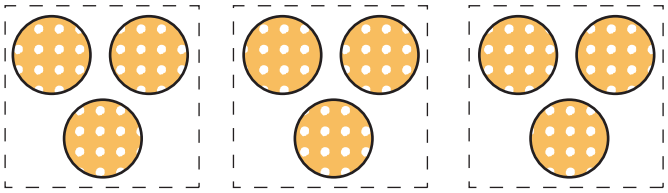

$5 \times 2 =$

6. $3 \times 3 =$